TEACHER CREATED DISCUSSION POSTER

Who Is Taller?

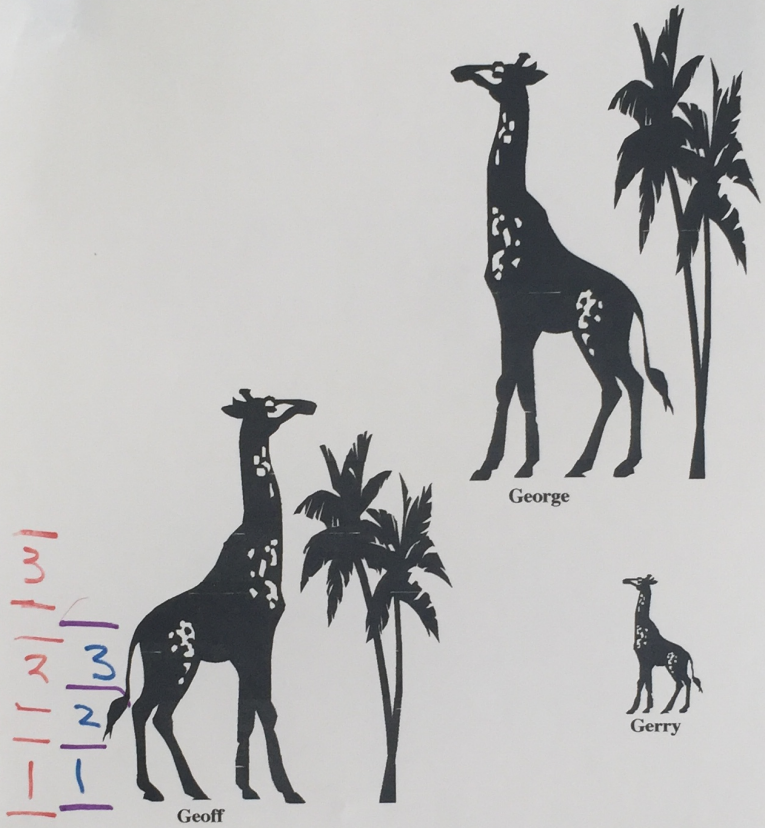

© Noyce Foundation 2004. To reproduce this document, permission must be granted by the Noyce Foundation: info@noycefdn.org

STUDENT METHOD 1: BLUE NUMBERS
ITERATE CUBES

AS OBSERVED

STUDENT METHOD 2: RED NUMBERS
ITERATE ALTERNATELY CUBES AND PENCIL WIDTHS

This material accompanies a videotaped lesson on Inside Mathematics (www.insidemathematics.org): Measuring Our World Indirect Measurement: Public Lesson. Austin, Texas: the Charles A. Dana Center at The University of Texas at Austin.

Who Is Taller?

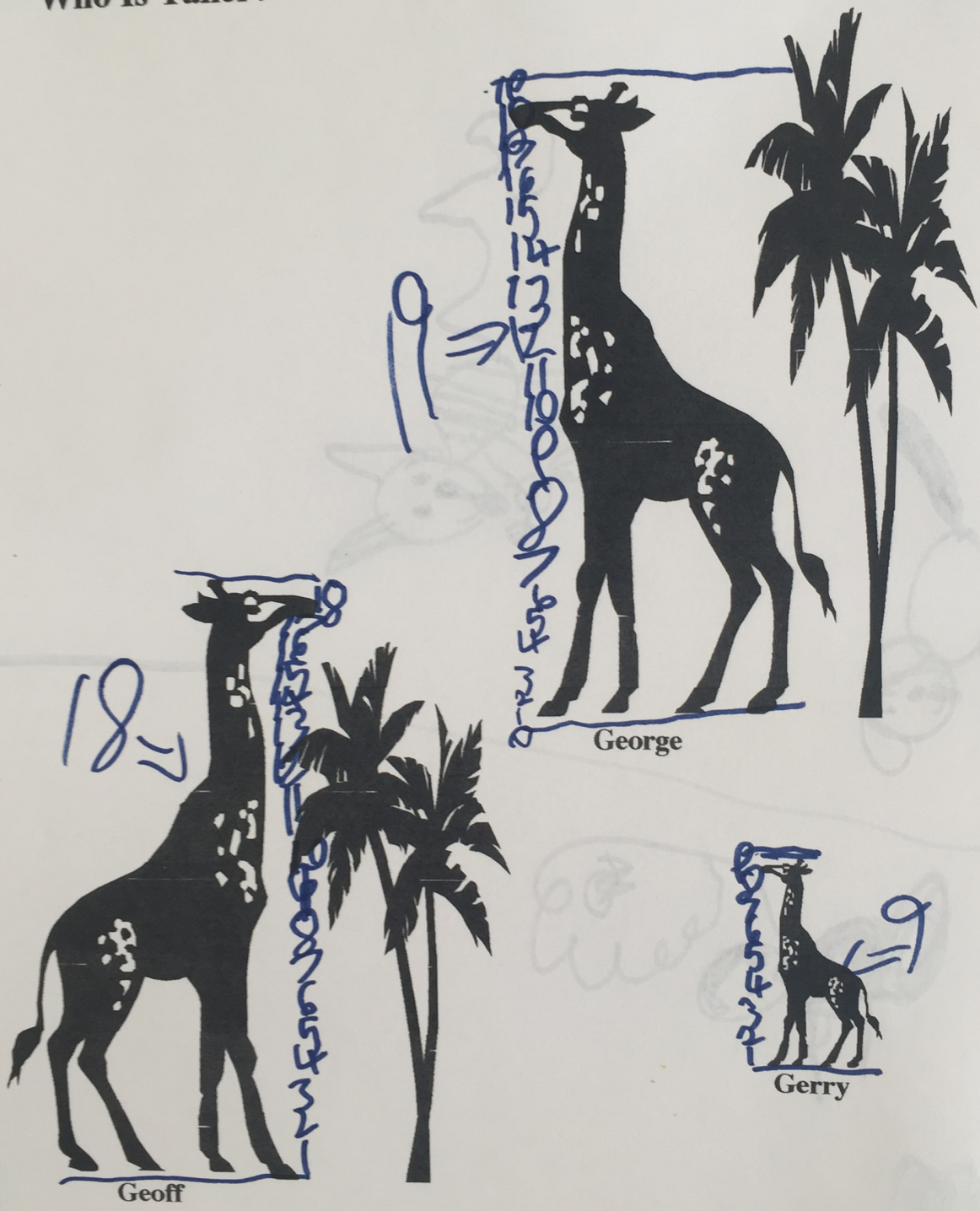

© Noyce Foundation 2004. To reproduce this document, permission must be granted by the Noyce Foundation: info@noycefdn.org

This material accompanies a videotaped lesson on Inside Mathematics (www.insidemathematics.org): Measuring Our World Indirect Measurement: Public Lesson. Austin, Texas: the Charles A. Dana Center at The University of Texas at Austin.

Who Is Taller?

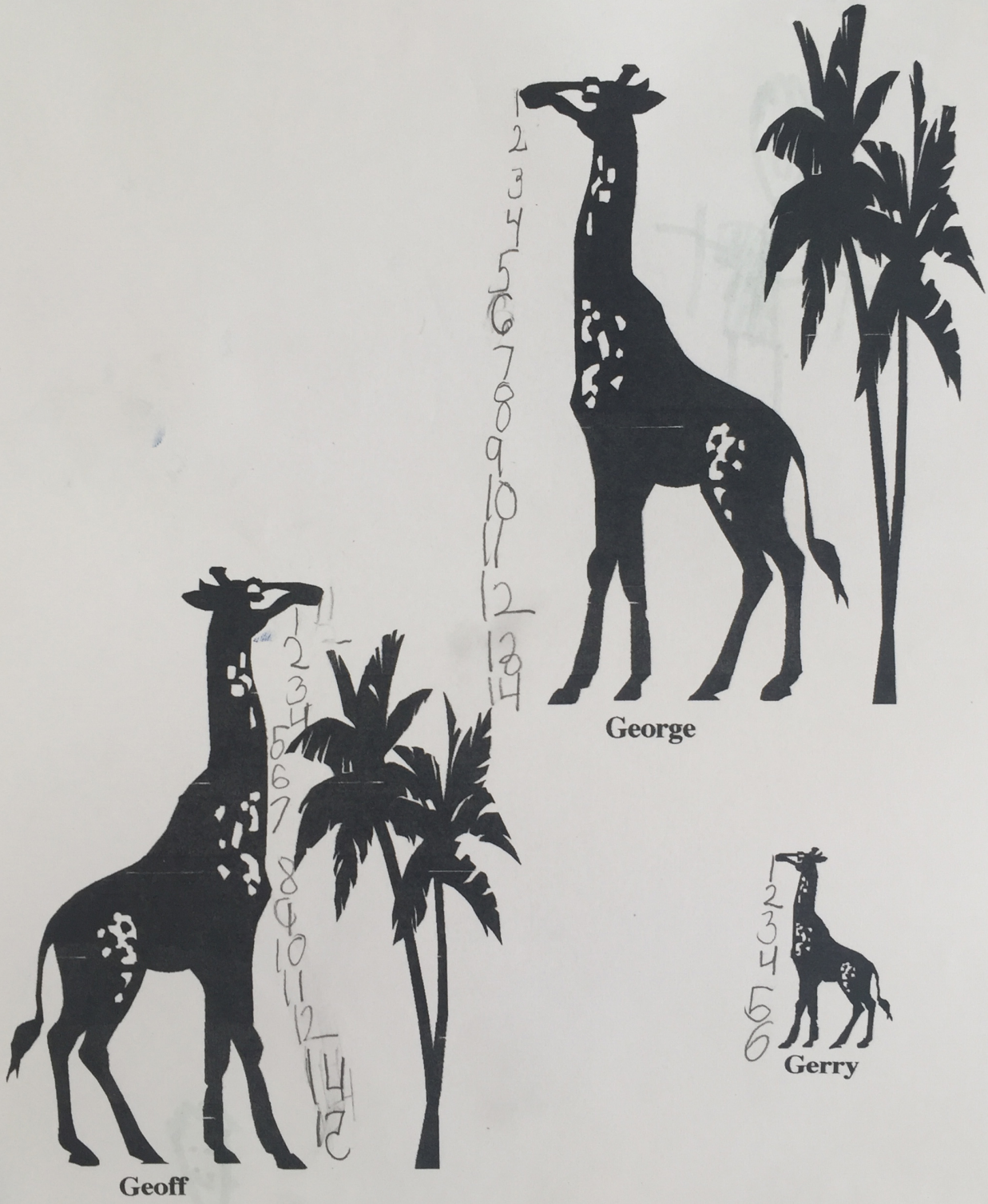

© Noyce Foundation 2004. To reproduce this document, permission must be granted by the Noyce Foundation: info@noycefdn.org

This material accompanies a videotaped lesson on Inside Mathematics (www.insidemathematics.org): Measuring Our World Indirect Measurement: Public Lesson. Austin, Texas: the Charles A. Dana Center at The University of Texas at Austin.

Who Is Taller?

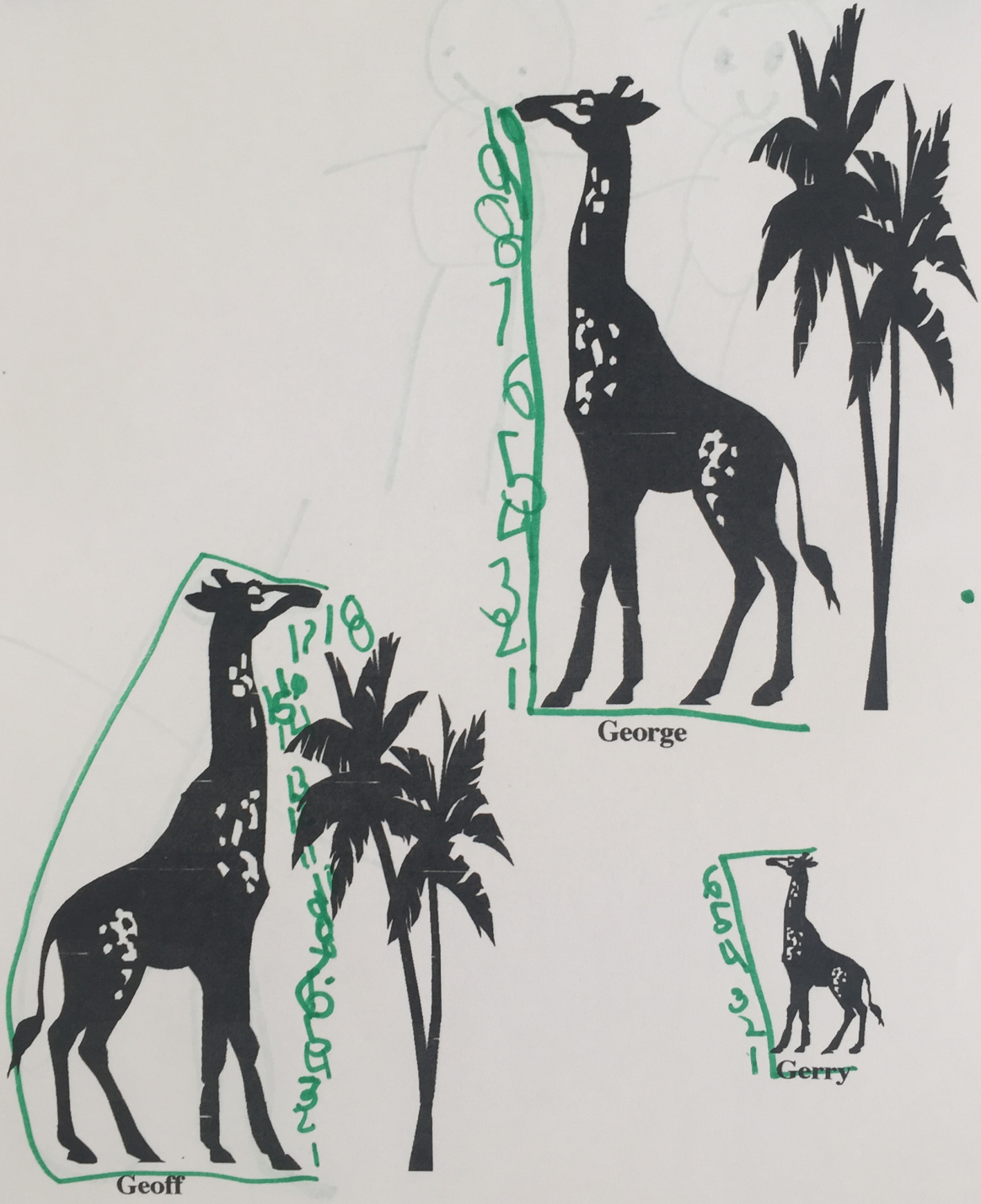

© Noyce Foundation 2004. To reproduce this document, permission must be granted by the Noyce Foundation: info@noycefdn.org

This material accompanies a videotaped lesson on Inside Mathematics (www.insidemathematics.org): Measuring Our World Indirect Measurement: Public Lesson. Austin, Texas: the Charles A. Dana Center at The University of Texas at Austin.

Who Is Taller?

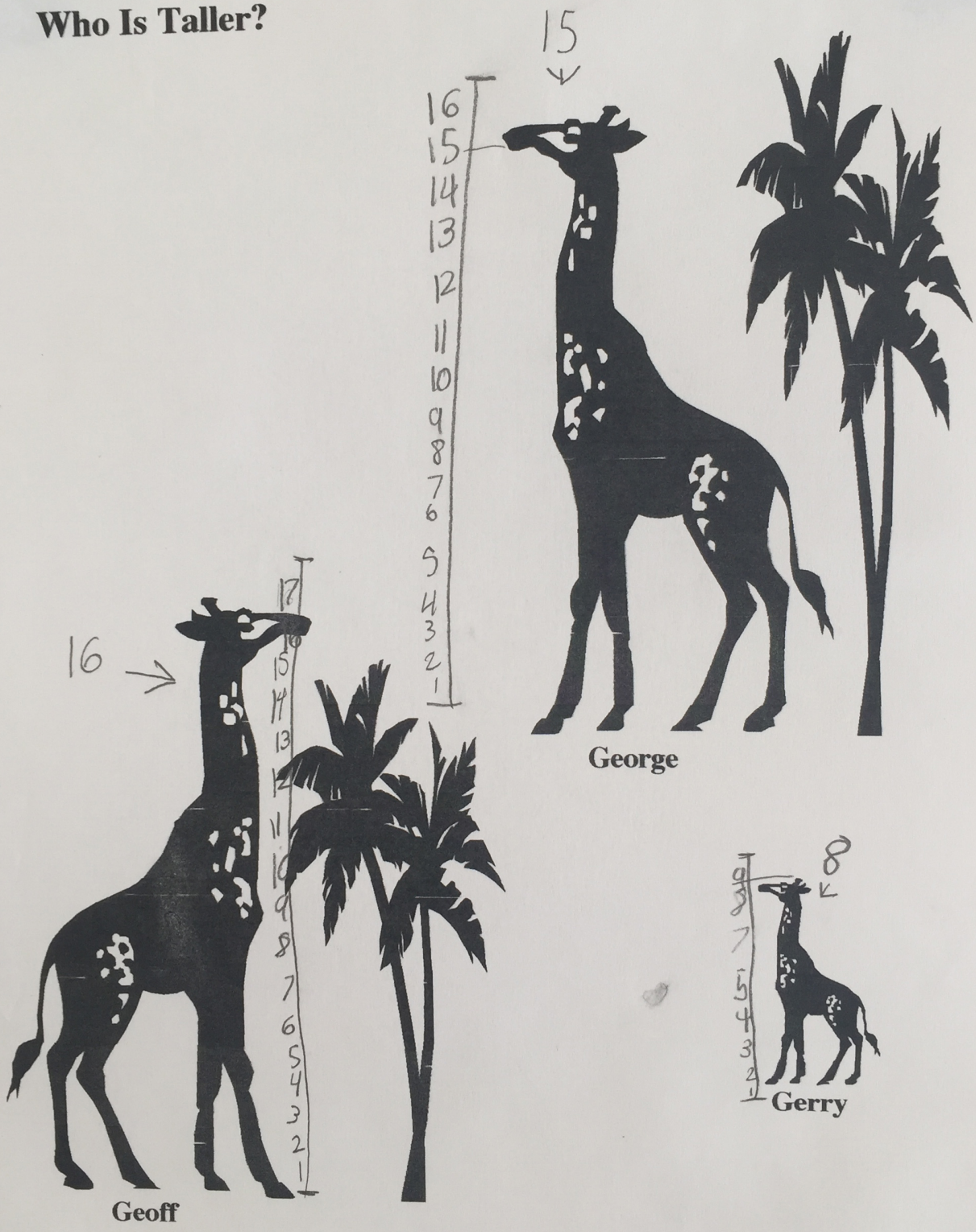

© Noyce Foundation 2004. To reproduce this document, permission must be granted by the Noyce Foundation: info@noycefdn.org

This material accompanies a videotaped lesson on Inside Mathematics (www.insidemathematics.org): Measuring Our World Indirect Measurement: Public Lesson. Austin, Texas: the Charles A. Dana Center at The University of Texas at Austin.

© Noyce Foundation 2004. To reproduce
info@noycefdn.org

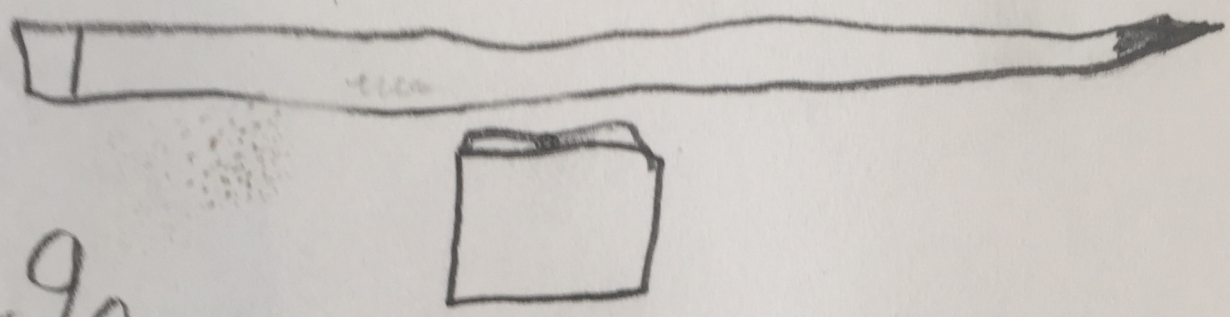

go
over
and
over

This material accompanies a videotaped lesson on Inside Mathematics (www.insidemathematics.org): Measuring Our World
Indirect Measurement: Public Lesson. Austin, Texas: the Charles A. Dana Center at The University of Texas at Austin.

Who Is Taller?

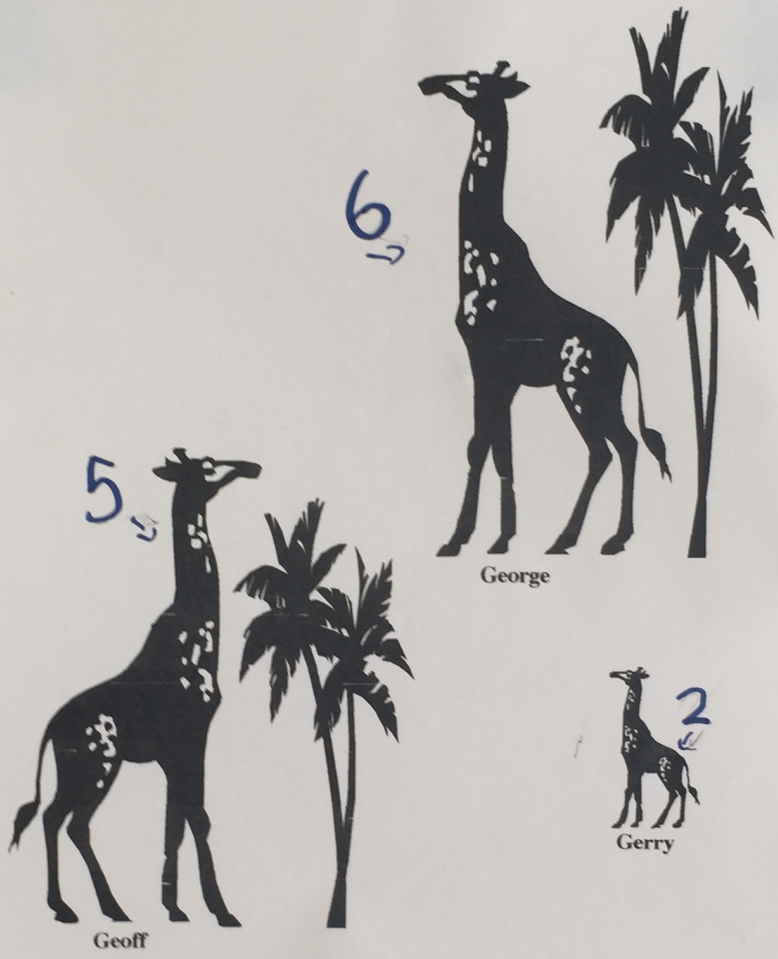

© Noyce Foundation 2004. To reproduce this document, permission must be granted by the Noyce Foundation: info@noycefdn.org

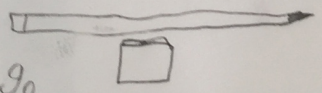

go over and over

This material accompanies a videotaped lesson on Inside Mathematics (www.insidemathematics.org): Measuring Our World Indirect Measurement: Public Lesson. Austin, Texas: the Charles A. Dana Center at The University of Texas at Austin.

Who Is Taller?

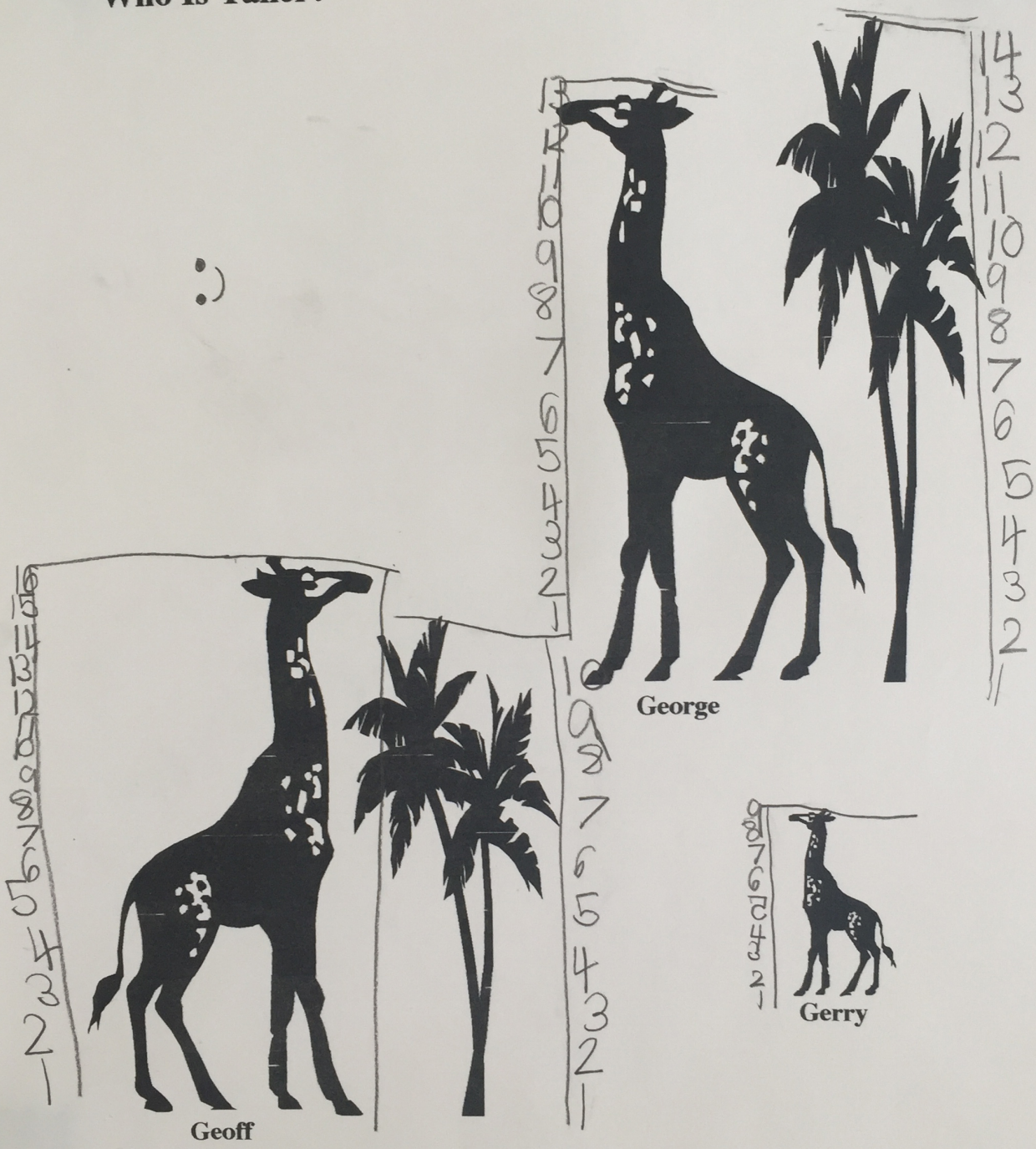

© Noyce Foundation 2004. To reproduce this document, permission must be granted by the Noyce Foundation: info@noycefdn.org

This material accompanies a videotaped lesson on Inside Mathematics (www.insidemathematics.org): Measuring Our World Indirect Measurement: Public Lesson. Austin, Texas: the Charles A. Dana Center at The University of Texas at Austin.

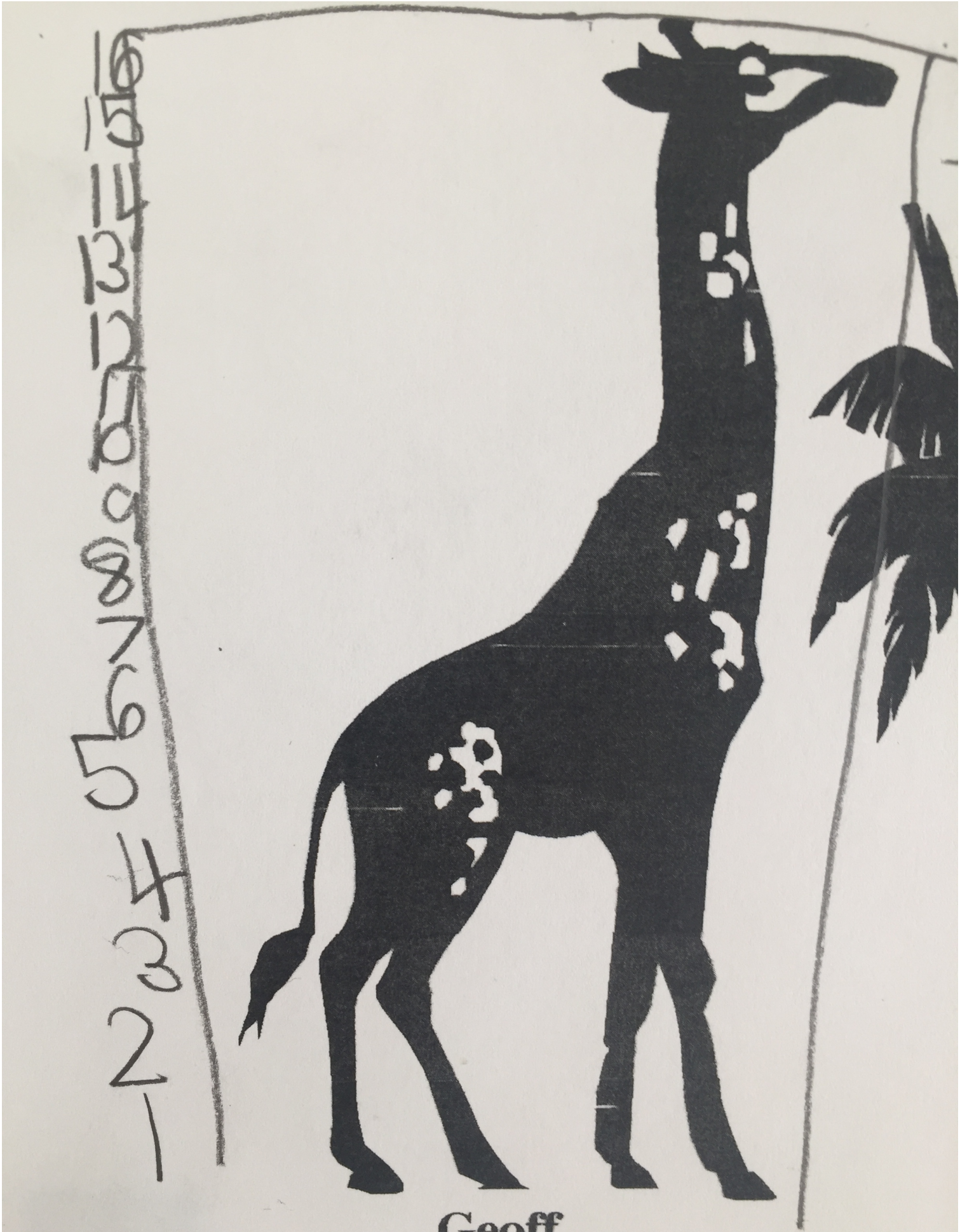

This material accompanies a videotaped lesson on Inside Mathematics (www.insidemathematics.org): Measuring Our World
Indirect Measurement: Public Lesson. Austin, Texas: the Charles A. Dana Center at The University of Texas at Austin.

Who Is Taller?

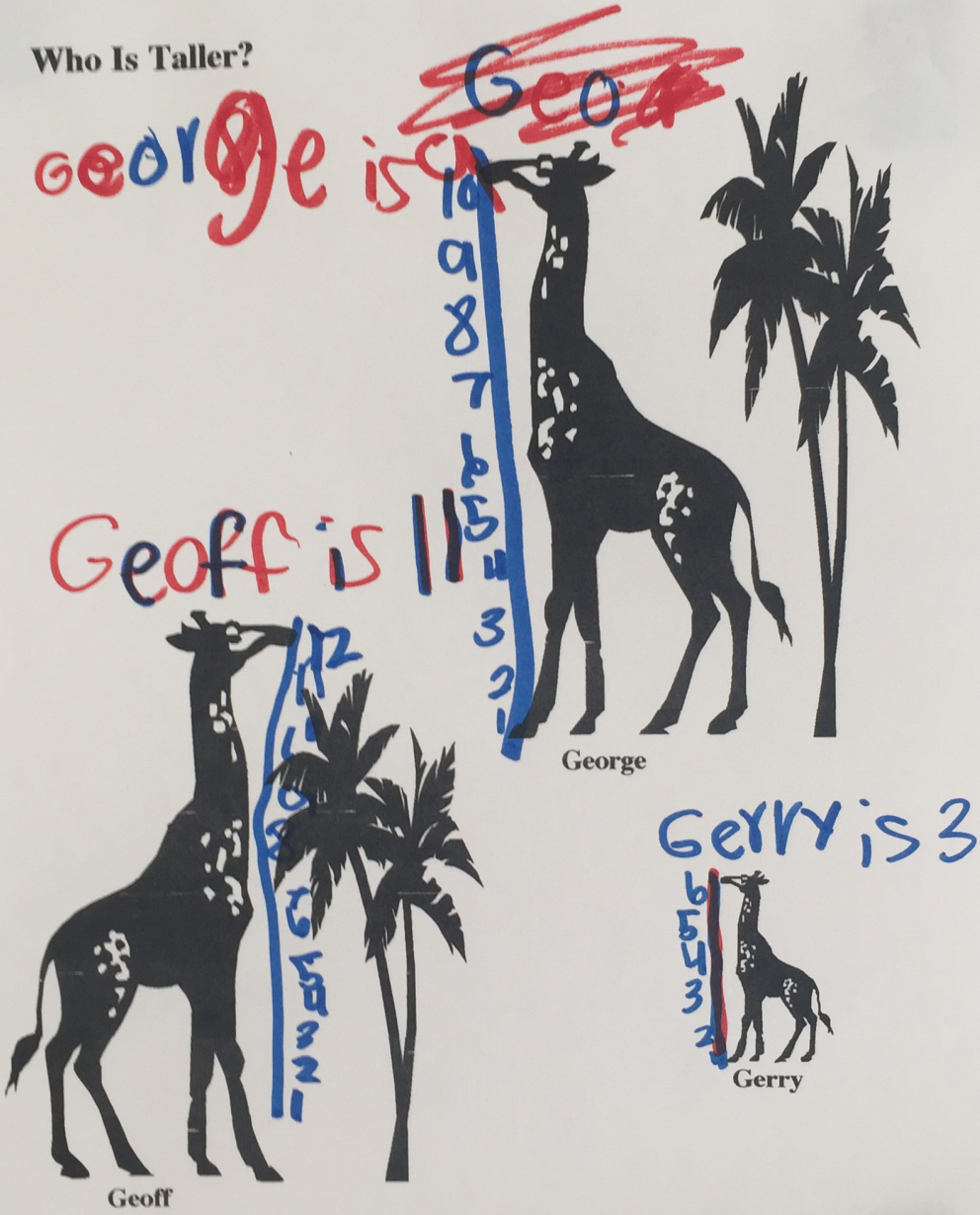

© Noyce Foundation 2004. To reproduce this document, permission must be granted by the Noyce Foundation: info@noycefdn.org

This material accompanies a videotaped lesson on Inside Mathematics (www.insidemathematics.org): Measuring Our World Indirect Measurement: Public Lesson. Austin, Texas: the Charles A. Dana Center at The University of Texas at Austin.

Who Is Taller?

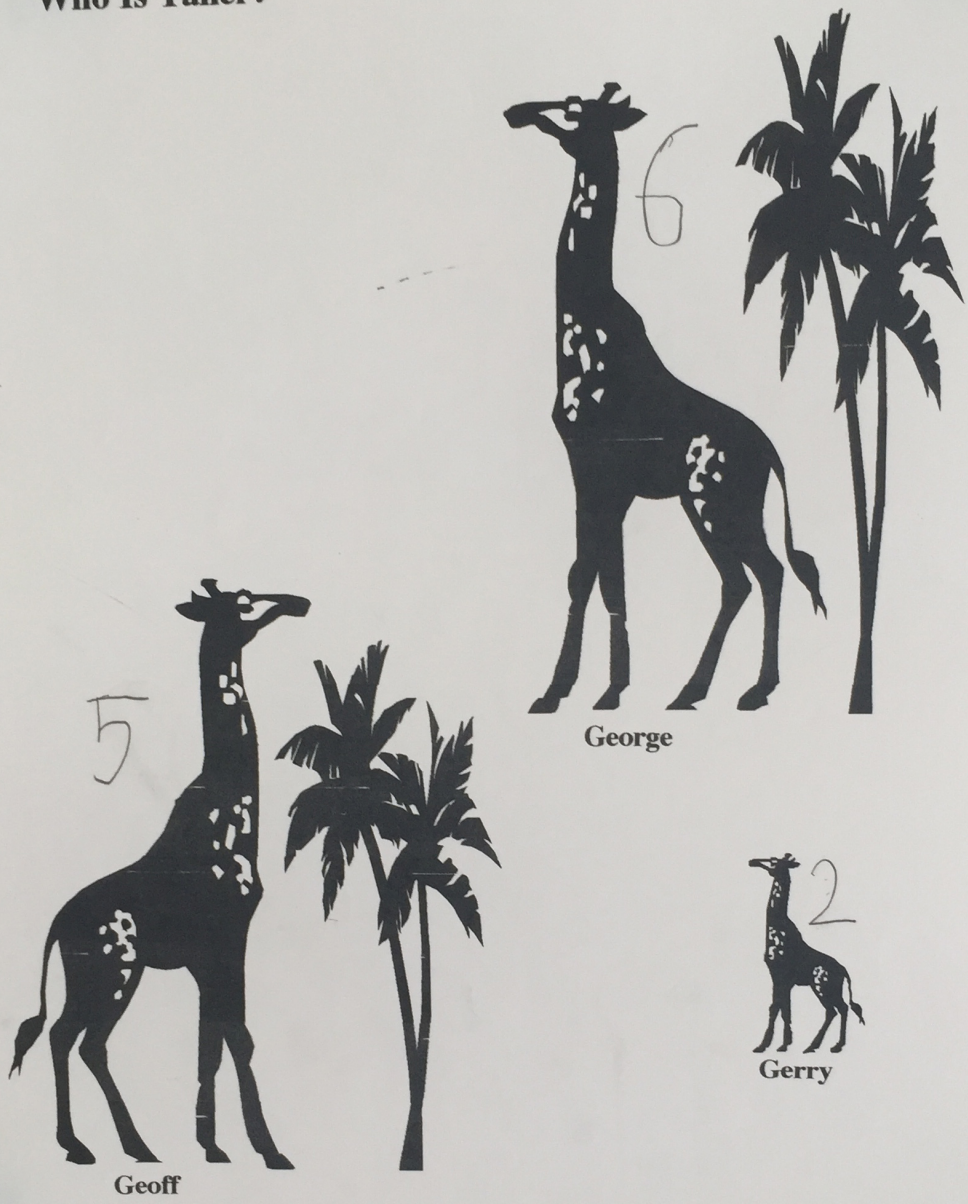

© Noyce Foundation 2004. To reproduce this document, permission must be granted by the Noyce Foundation: info@noycefdn.org

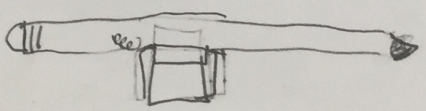

This material accompanies a videotaped lesson on Inside Mathematics (www.insidemathematics.org): Measuring Our World Indirect Measurement: Public Lesson. Austin, Texas: the Charles A. Dana Center at The University of Texas at Austin.

Who Is Taller?

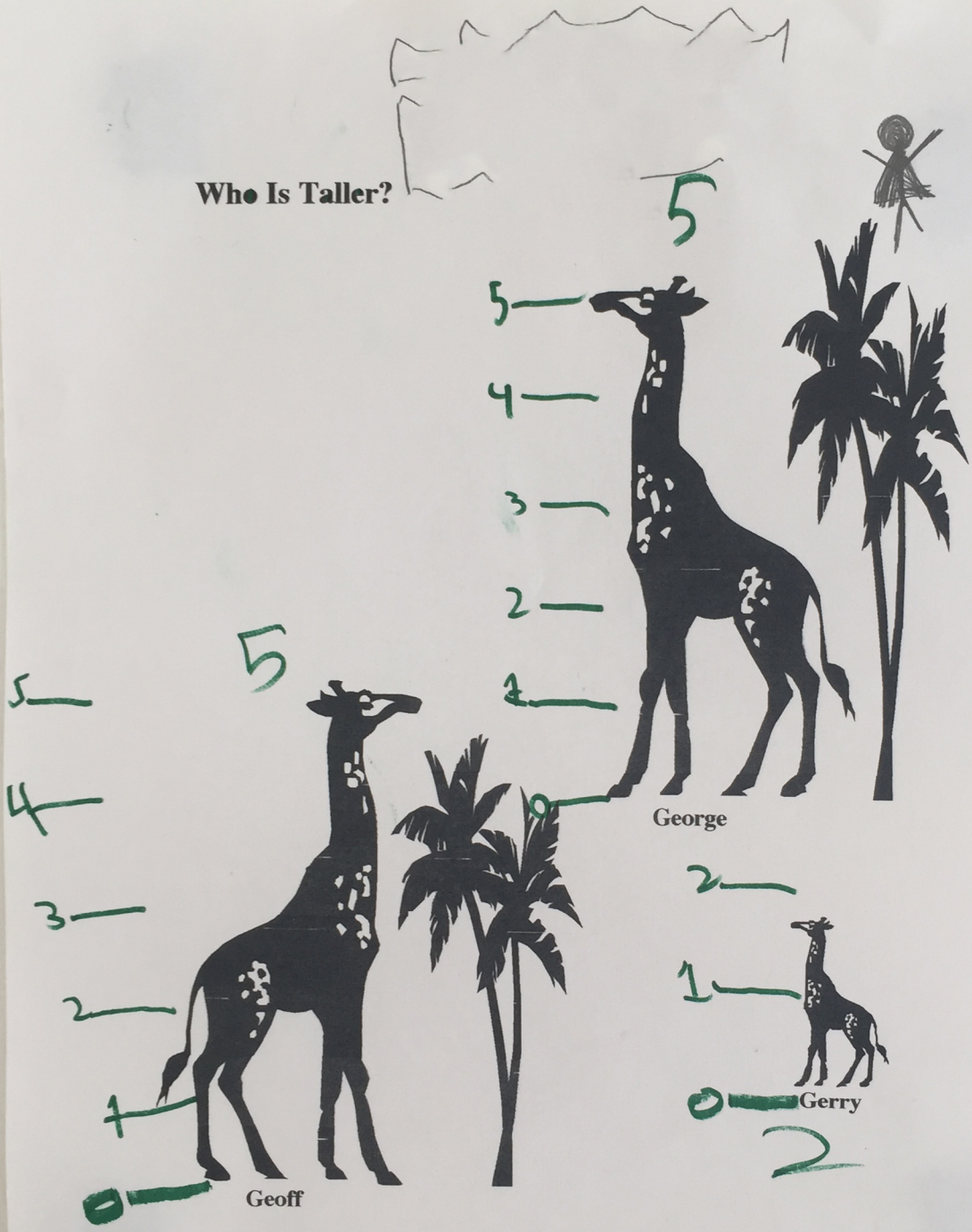

© Noyce Foundation 2004. To reproduce this document, permission must be granted by the Noyce Foundation: info@noycefdn.org

This material accompanies a videotaped lesson on Inside Mathematics (www.insidemathematics.org): Measuring Our World Indirect Measurement: Public Lesson. Austin, Texas: the Charles A. Dana Center at The University of Texas at Austin.

Who Is Taller?

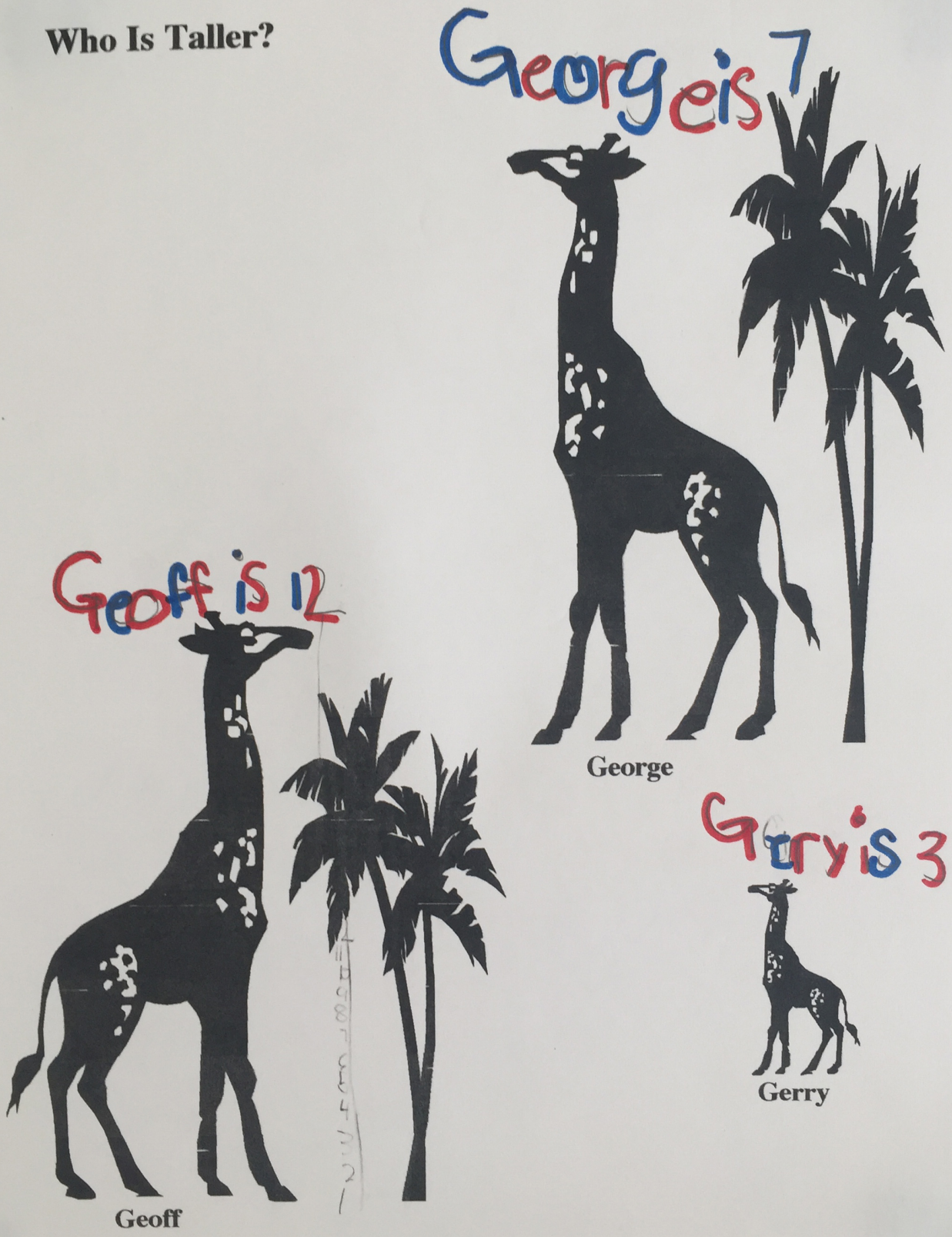

© Noyce Foundation 2004. To reproduce this document, permission must be granted by the Noyce Foundation: info@noycefdn.org

This material accompanies a videotaped lesson on Inside Mathematics (www.insidemathematics.org): Measuring Our World Indirect Measurement: Public Lesson. Austin, Texas: the Charles A. Dana Center at The University of Texas at Austin.

Who Is Taller?

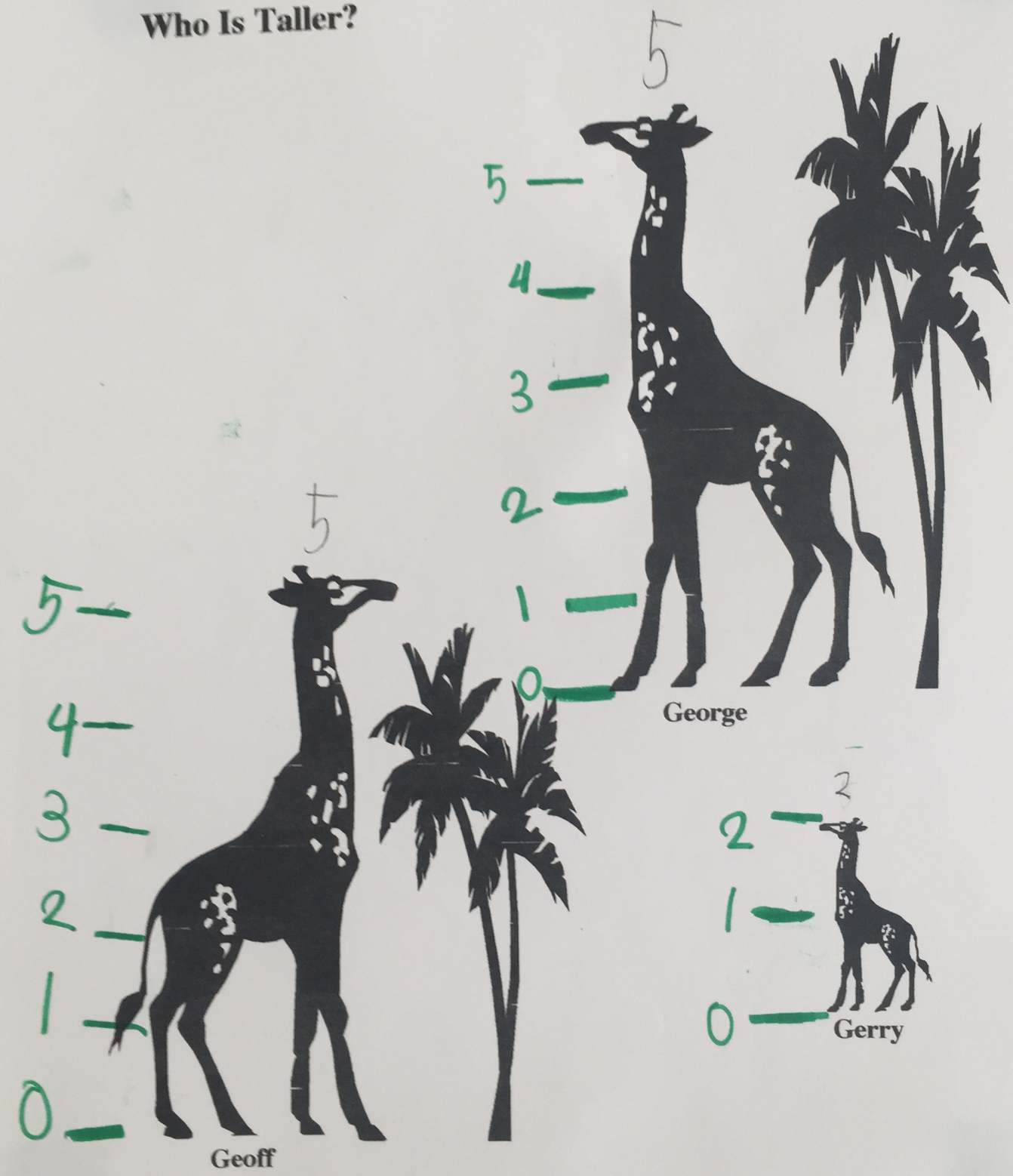

© Noyce Foundation 2004. To reproduce this document, permission must be granted by the Noyce Foundation: info@noycefdn.org.
This material accompanies a videotaped lesson on Inside Mathematics (www.insidemathematics.org): Measuring Our World Indirect Measurement: Public Lesson. Austin, Texas: the Charles A. Dana Center at The University of Texas at Austin.